Plus

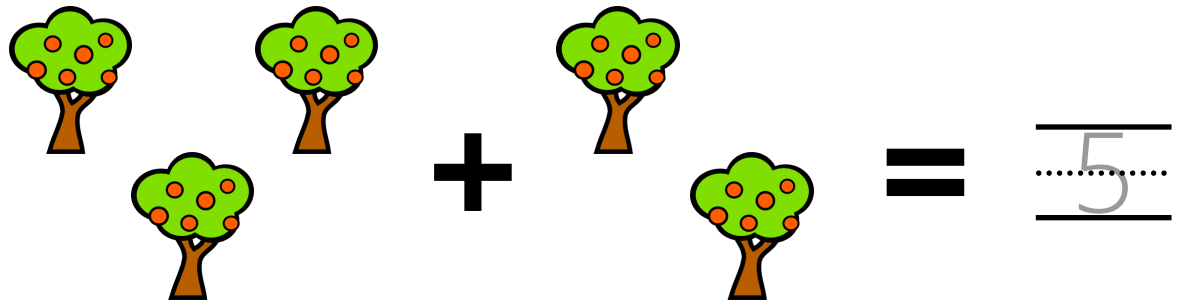

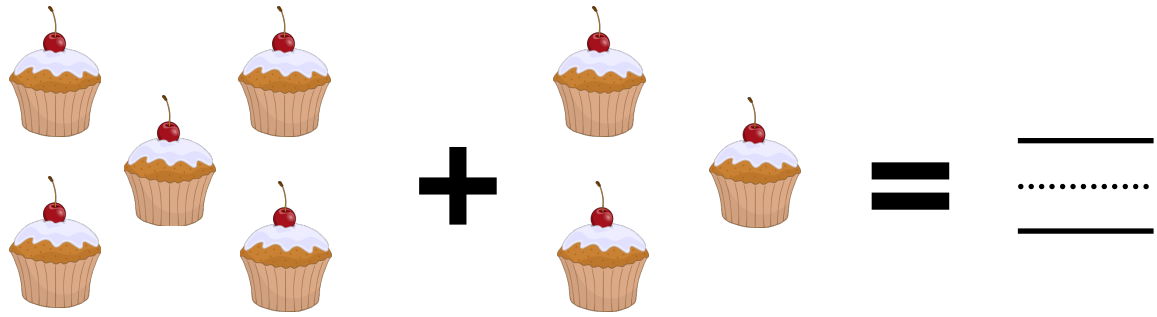

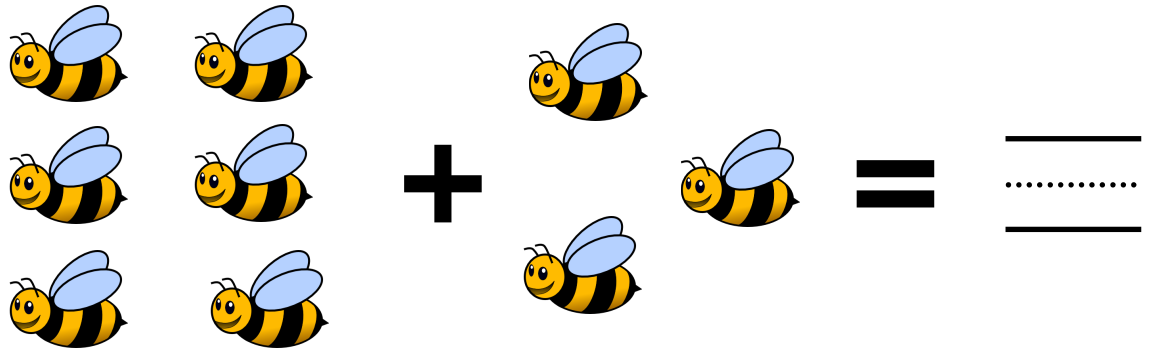

© legoglektie.dk

Plus

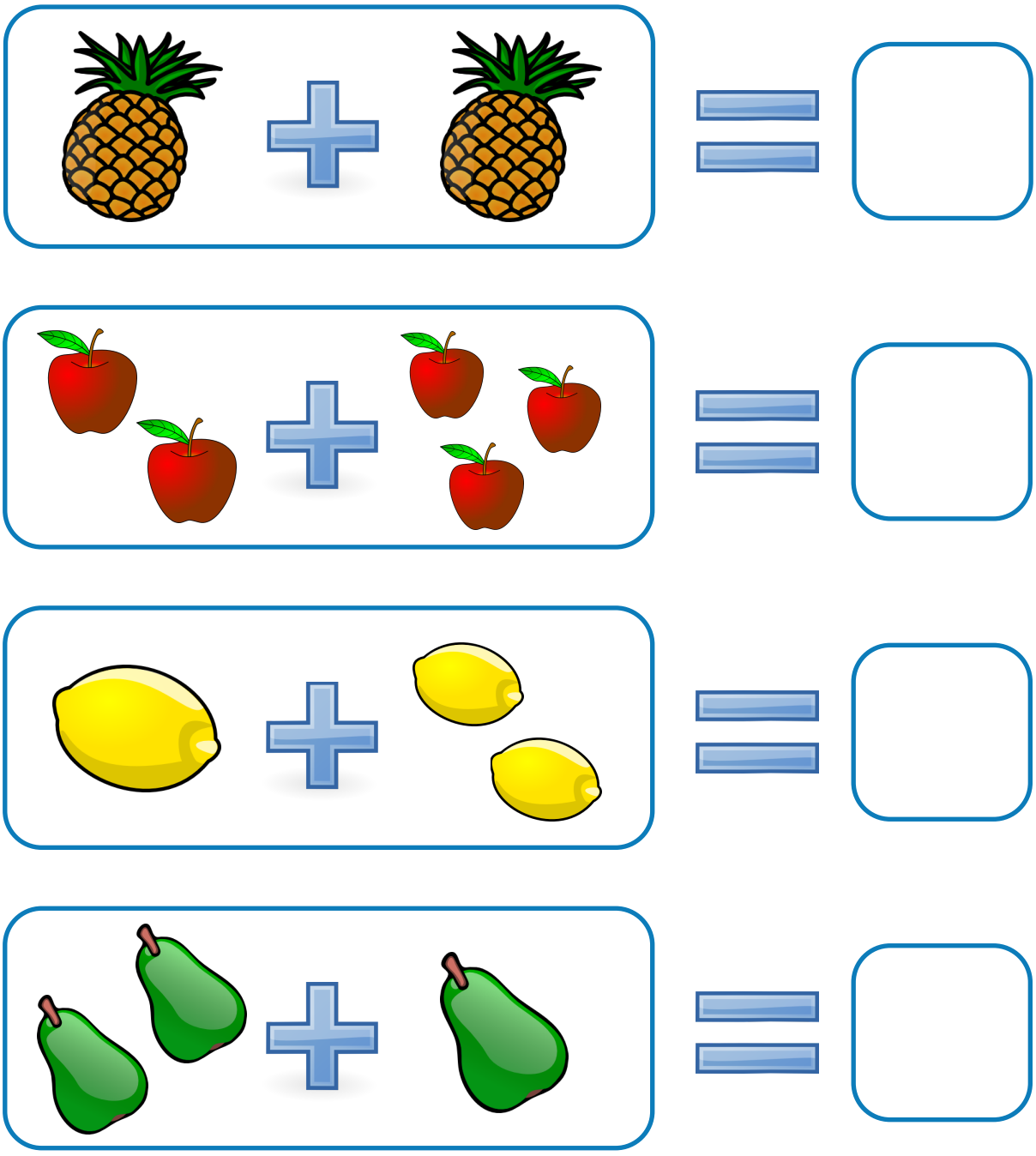

© legoglektie.dk

Plus

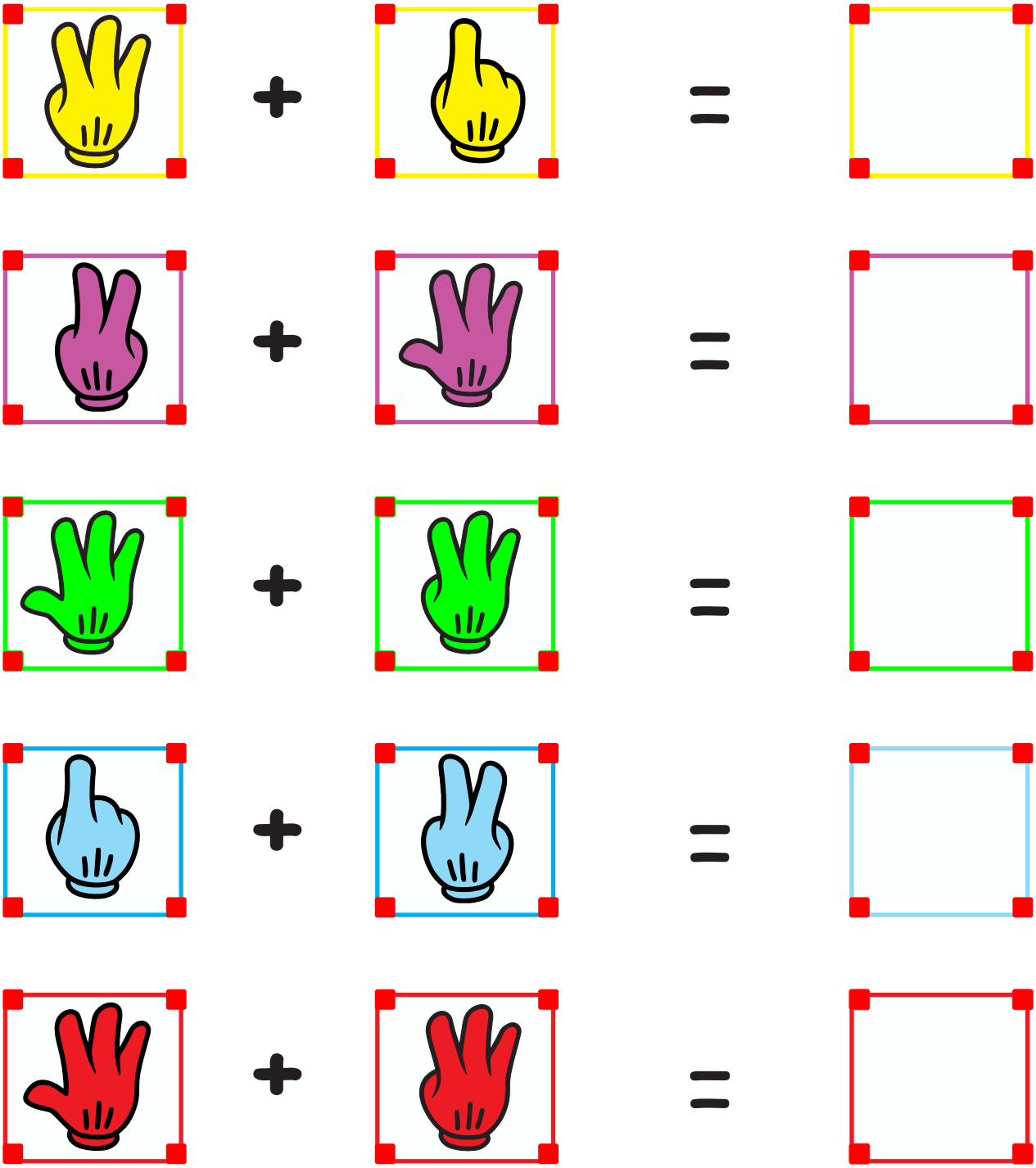

Tæl fingerne og skriv hvor mange der er I alt.

©legoglektie.dk

Plus

Hvor mange prikker er der i alt. Tæl, farv og skriv.

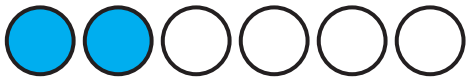

2 + 4 =

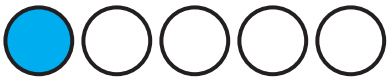

1 + 4 =

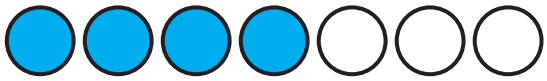

4 + 3 =

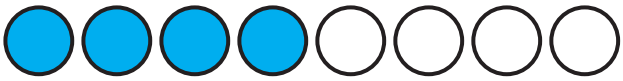

4 + 4 =

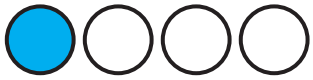

1 + 3 =

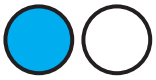

1 + 1 =

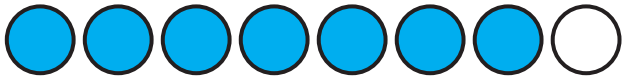

7 + 1 =

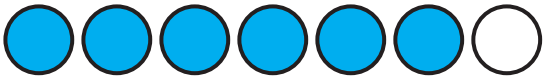

6 + 1 =

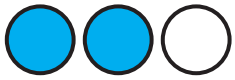

2 + 1 =

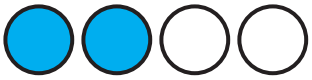

2 + 2 =

©legoglektie.dk

Plus

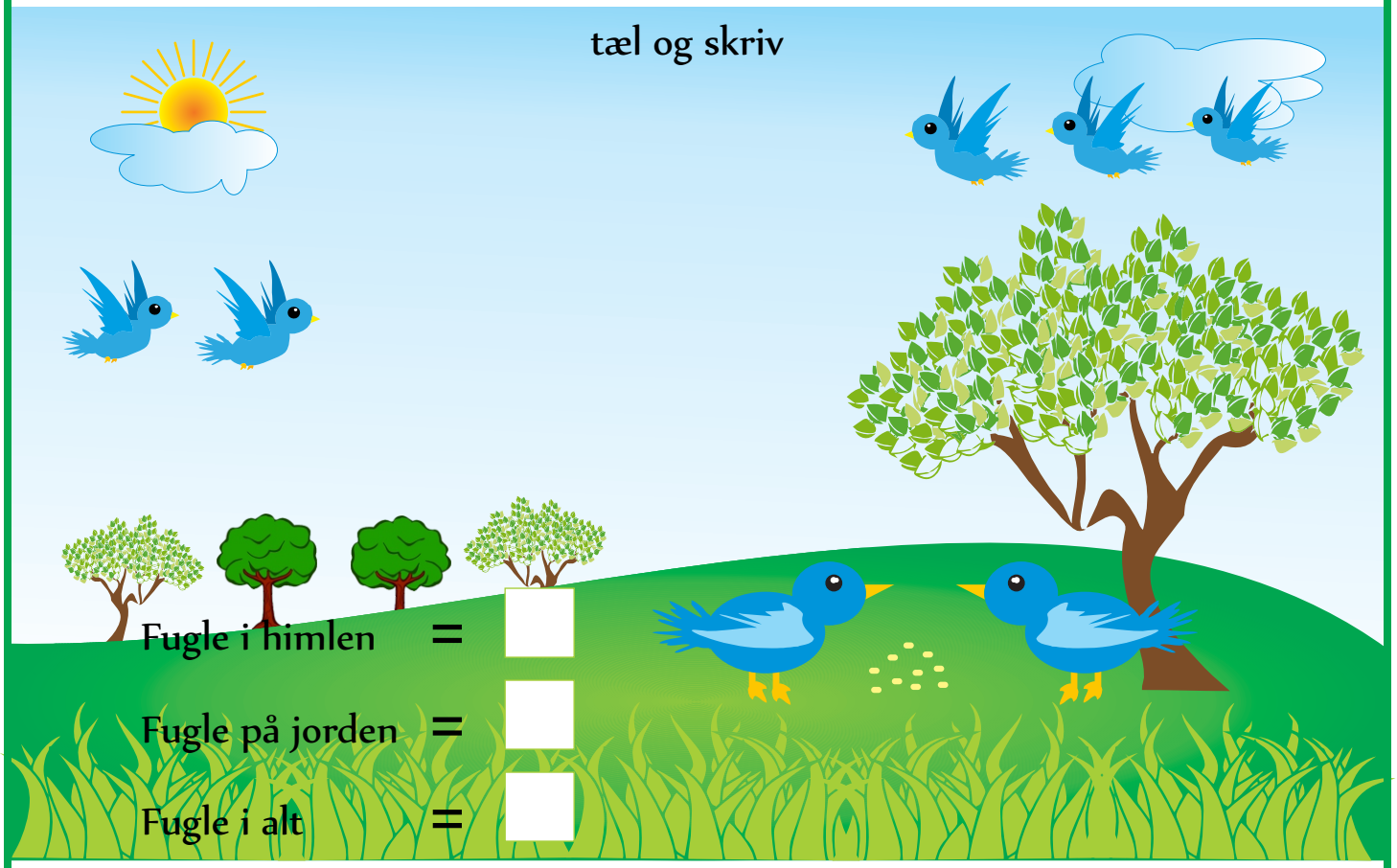

tæl og skriv

Fugle i himlen = ☐

Fugle på jorden = ☐

Fugle i alt = ☐

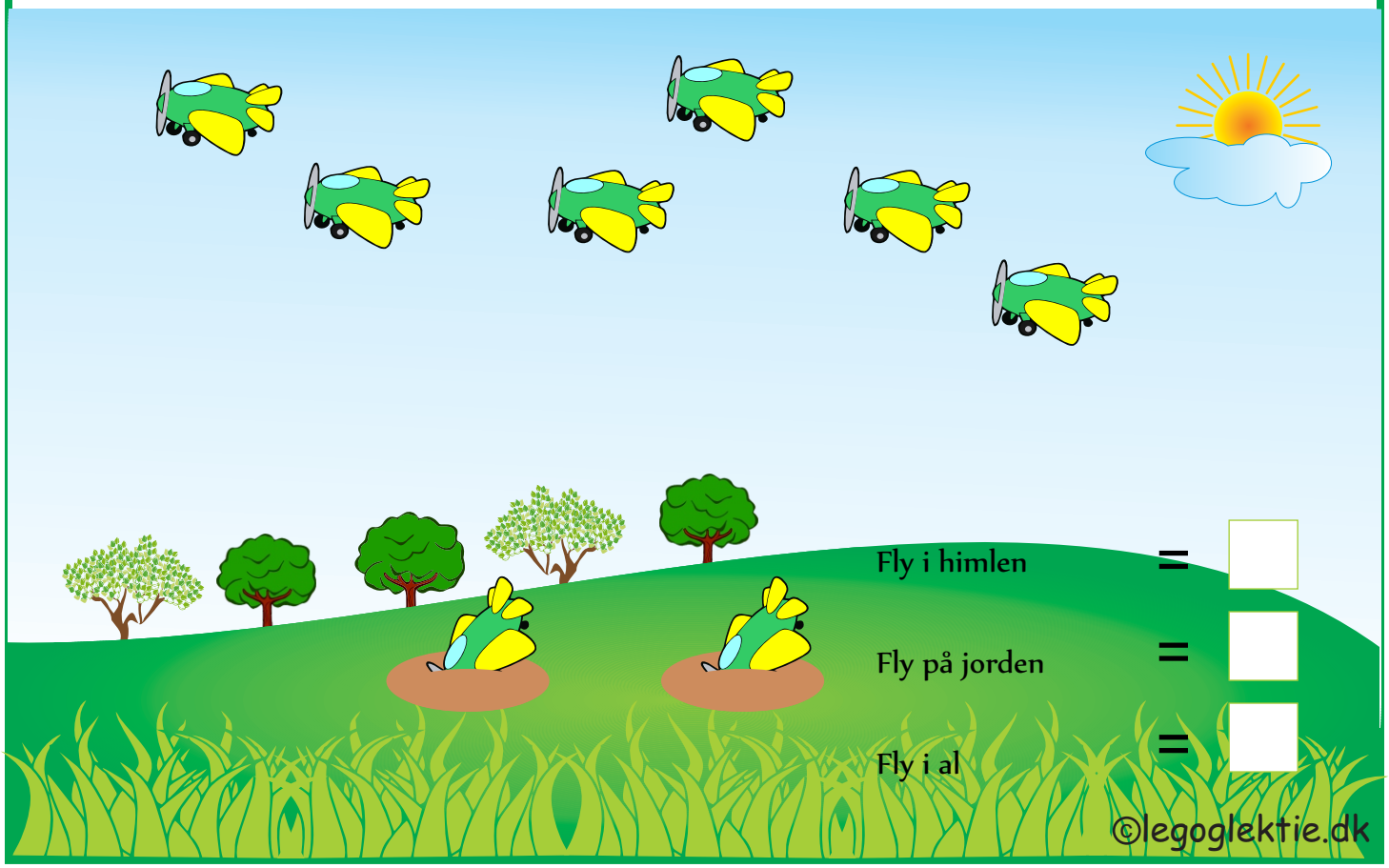

Fly i himlen = ☐

Fly på jorden = ☐

Fly i al = ☐

©legoglektie.dk

Plus

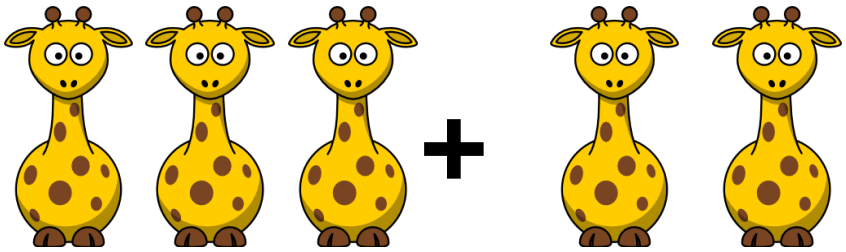

+ = ____

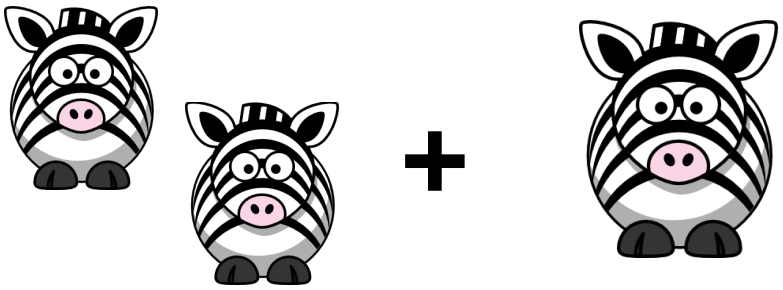

+ = ____

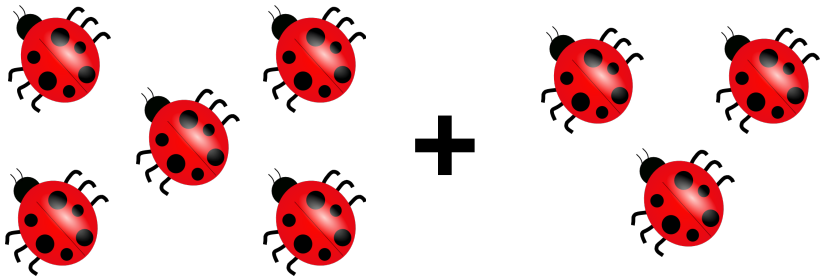

+ = ____

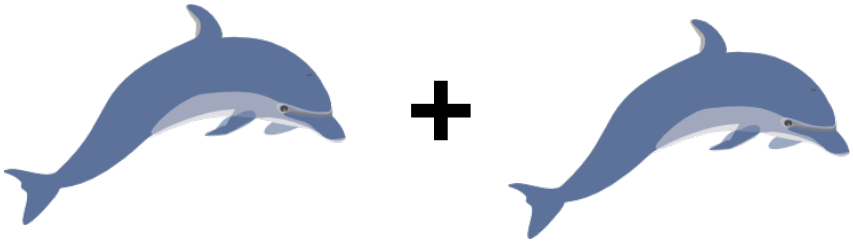

+ = ____

© legoglektie.dk

Plus

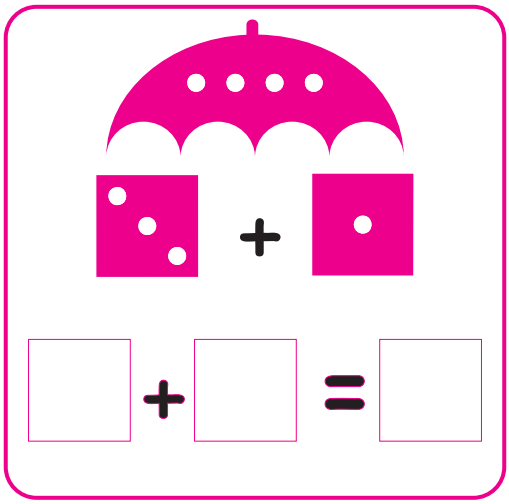

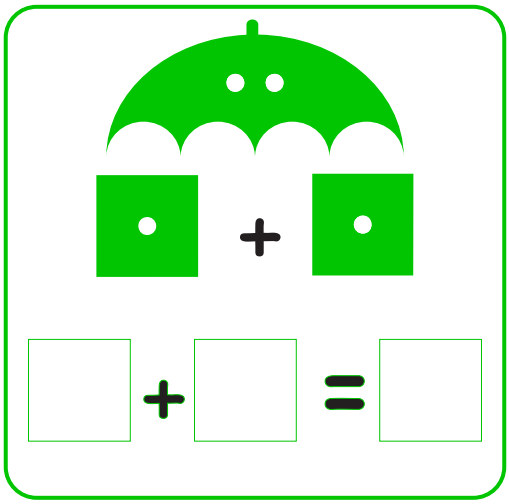

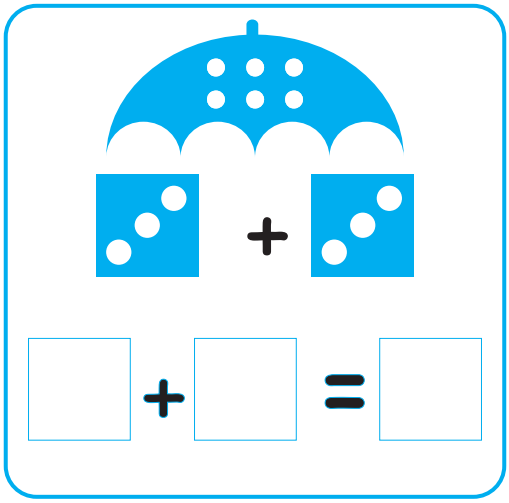

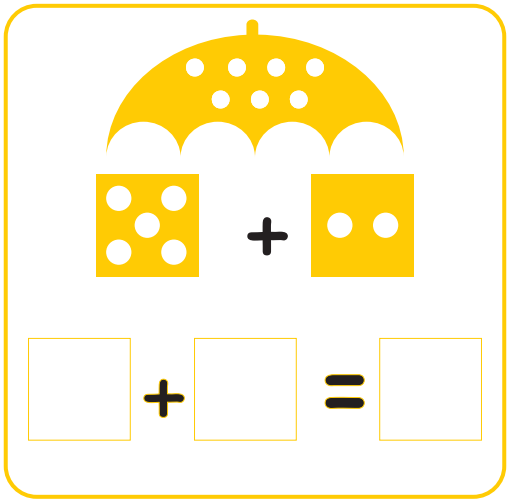

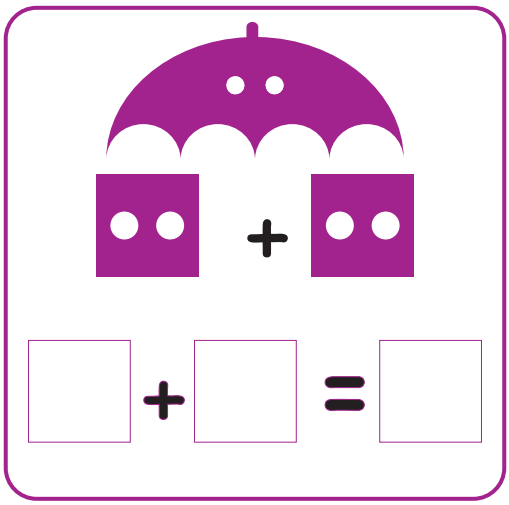

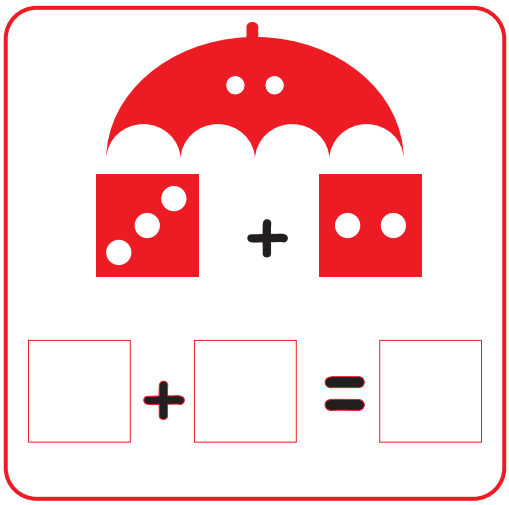

Tæl prikkerne og skriv tallet.

©legoglektie.dk

Plus

Plus tallene og skriv resultatet.

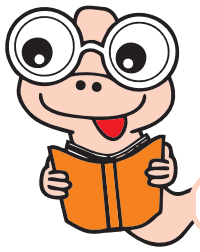

2 + 1 =

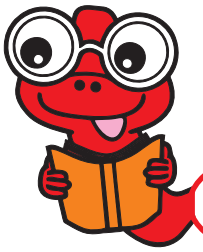

2 + 3 =

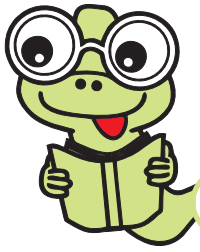

3 + 2 =

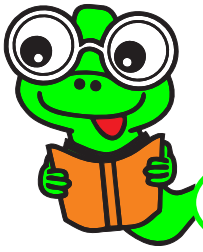

4 + 2 =

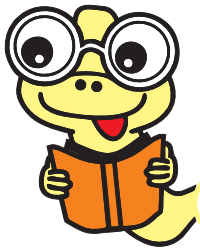

1 + 4 =

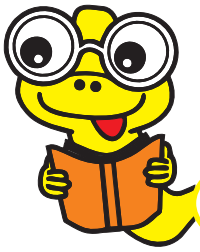

6 + 3 =

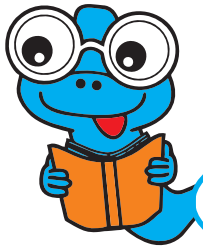

4 + 2 =

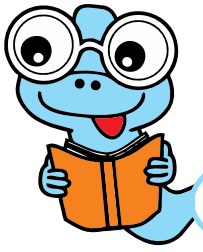

5 + 1 =

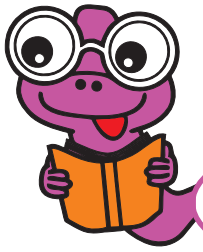

3 + 3 =

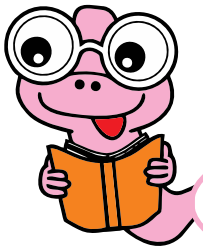

1 + 1 =

©legoglektie.dk

Plus

Udregn og skriv det rigtige tal.

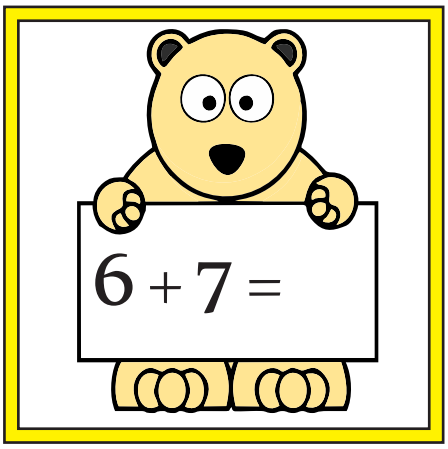

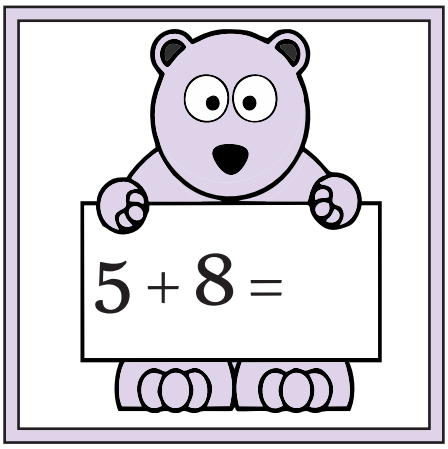

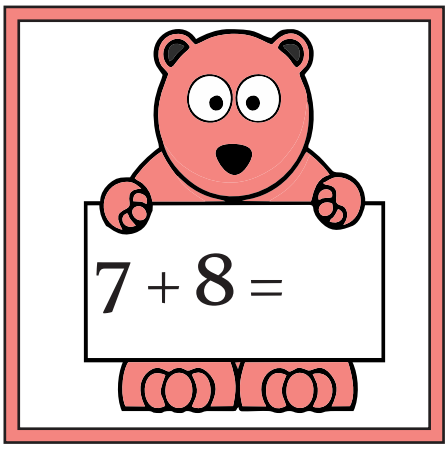

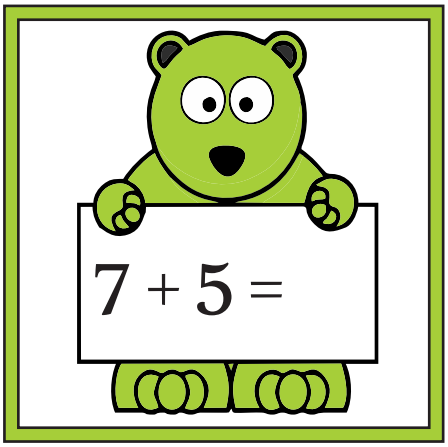

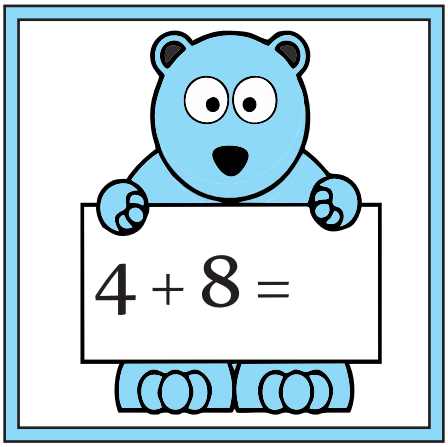

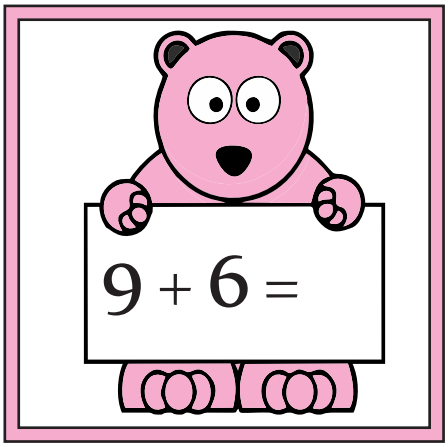

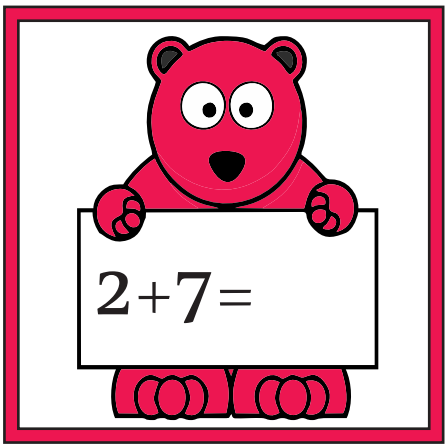

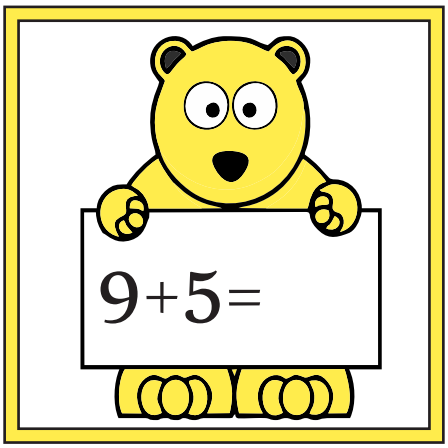

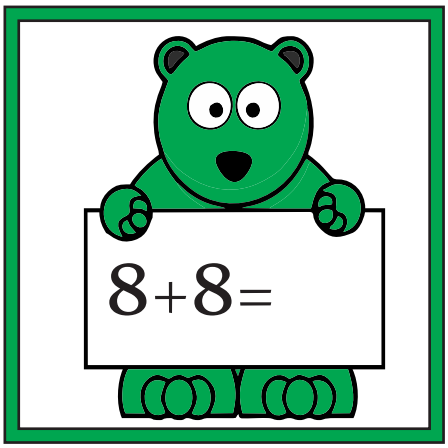

©legoglektie.dk

Plus

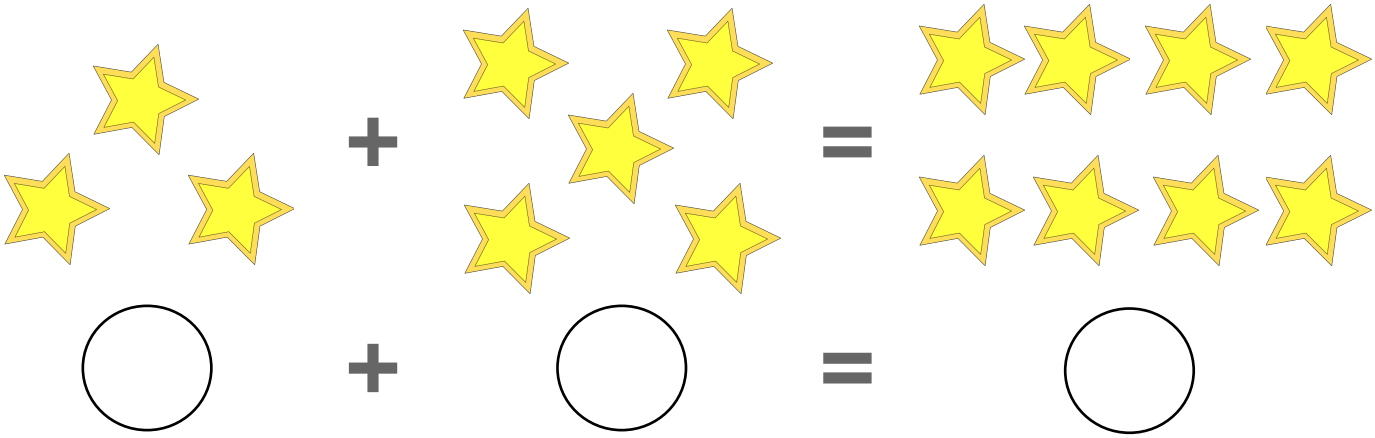

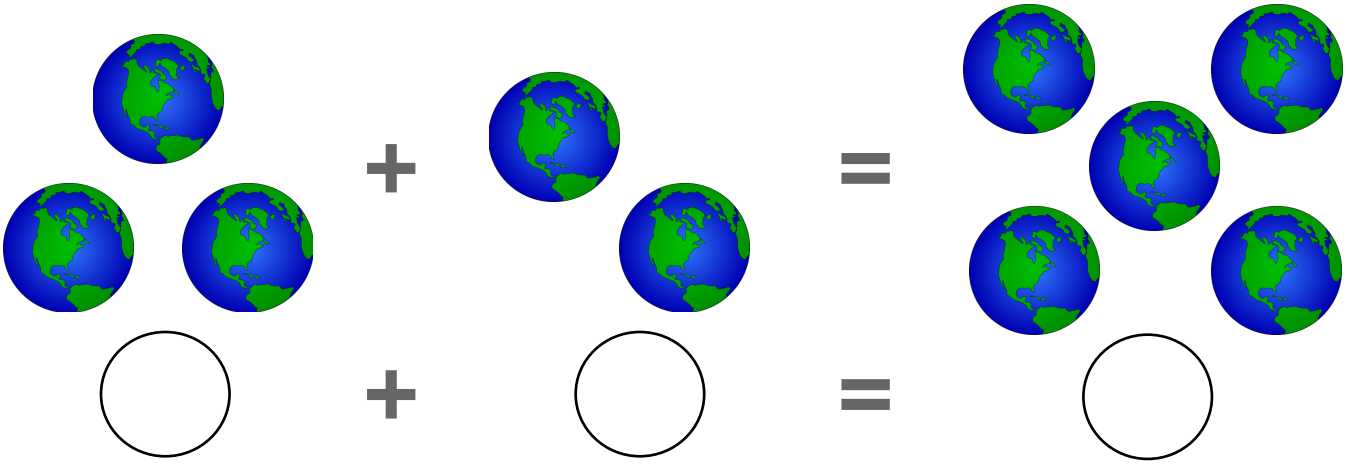

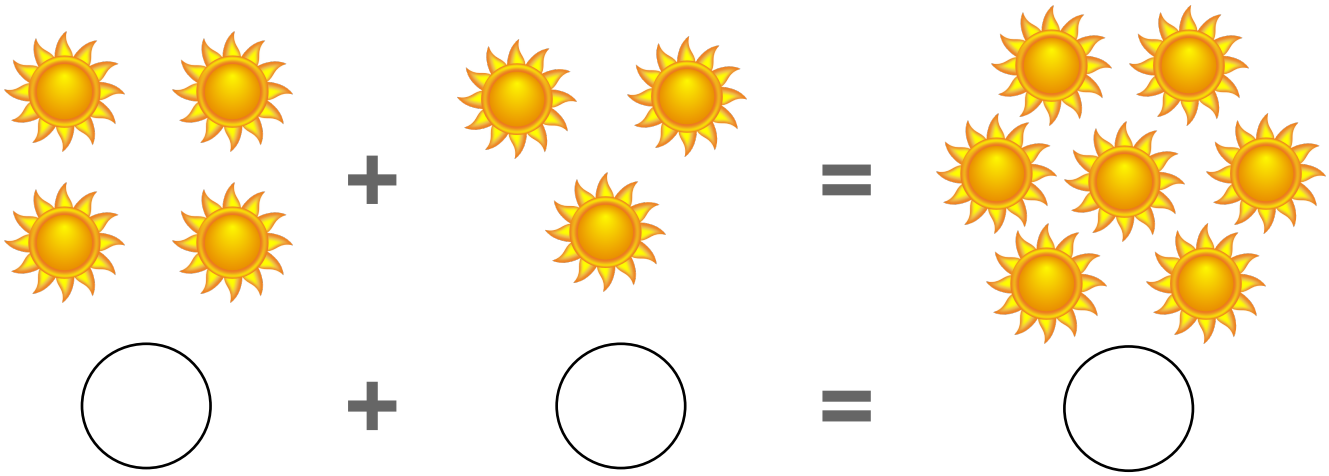

© legoglektie.dk

Tæl

Tæl kasserne og sæt ring om det rigtige tal.

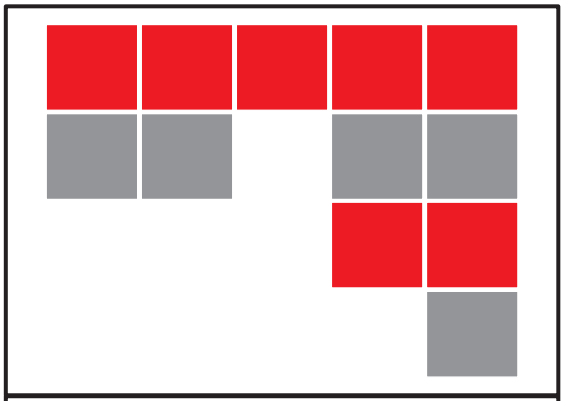

20 10 12

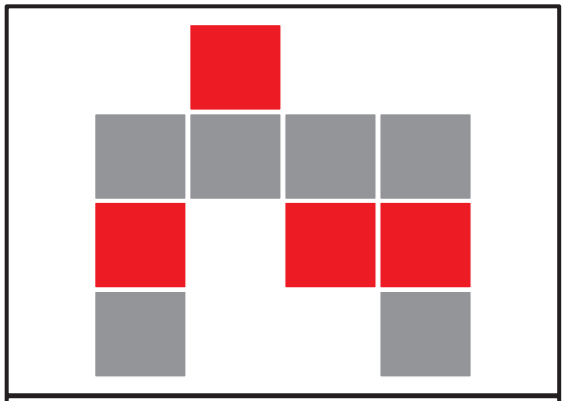

15 10 20

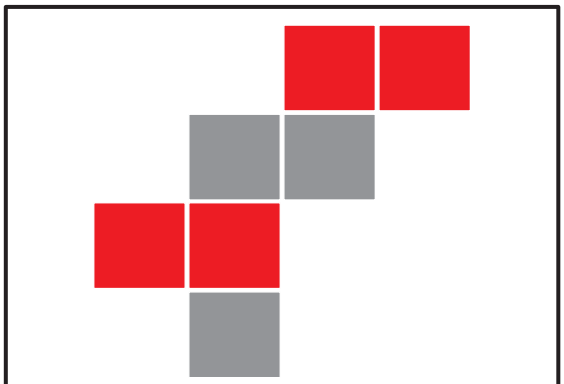

10 9 7

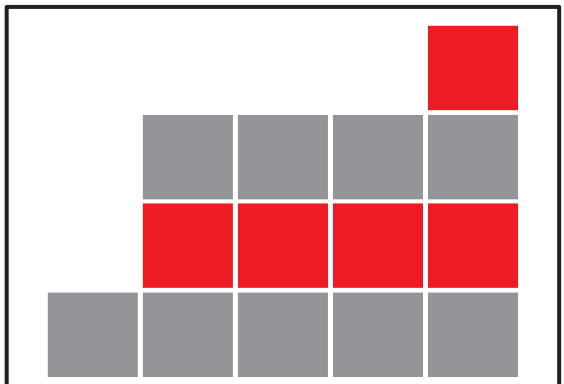

19 16 14

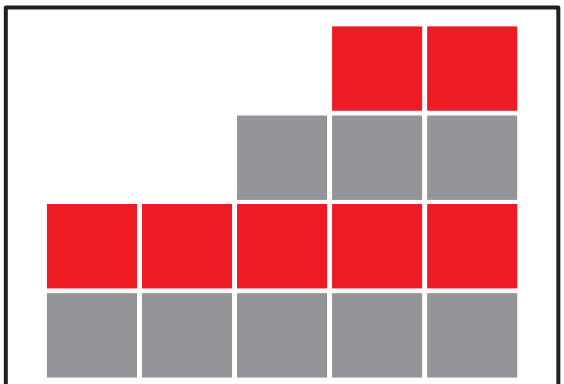

15 19 11

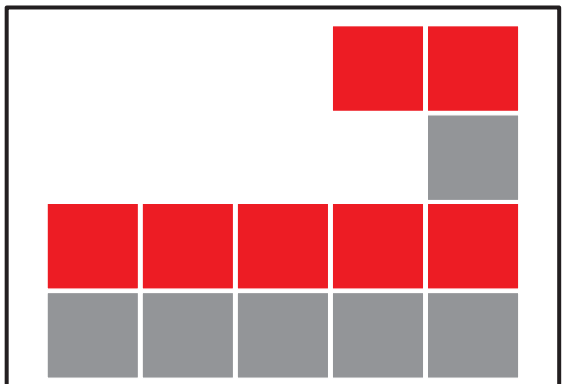

20 14 13

©legoglektie.dk

Plus

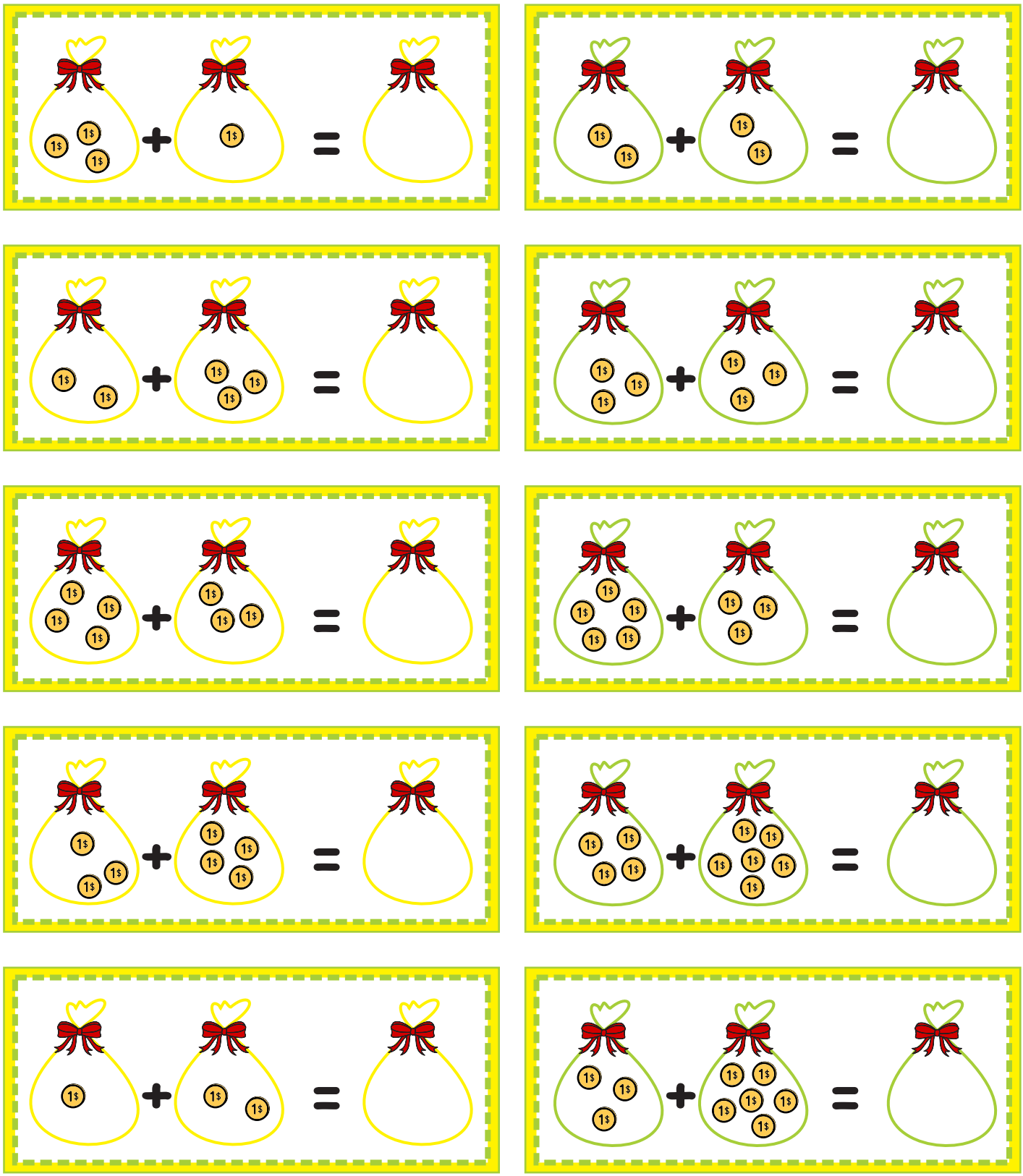

Tæl mønterne og skriv tallet.

©legoglektie.dk

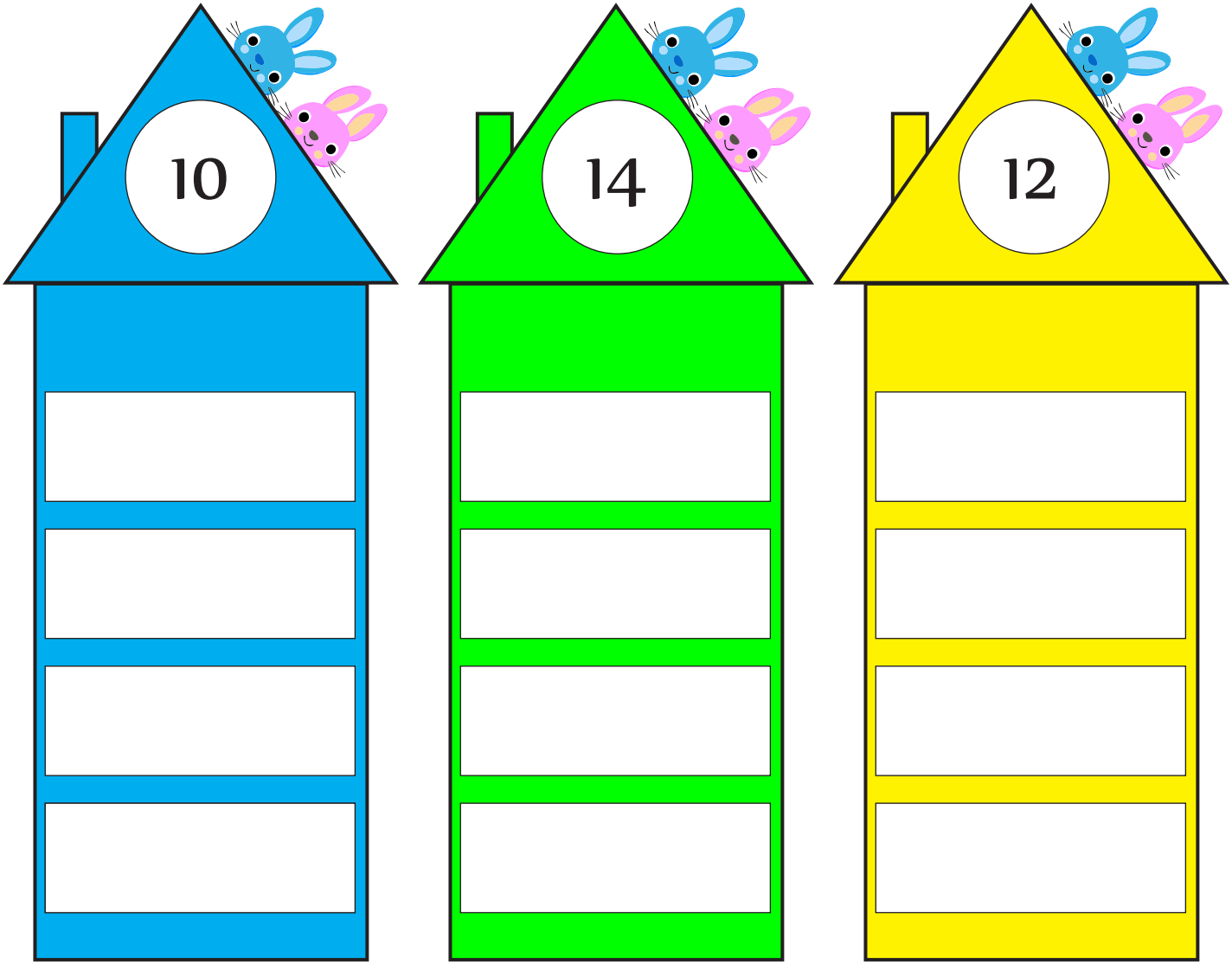

Klip regnestykkerne ud og sæt dem i de rigtige huse.

5 + 5	4 + 6	7 + 5
7 + 4	6 + 6	6 + 8
7 + 7	9 + 5	3 + 7
6 + 4	8 + 6	10 + 4

©legoglektie.dk

Minus

4 æbler var på et træ
2 æbler faldt af.

4 - 2 = ☐

7 æbler var på et træ
2 æbler faldt af.

7 - 2 = ☐

©legoglektie.dk

Plus

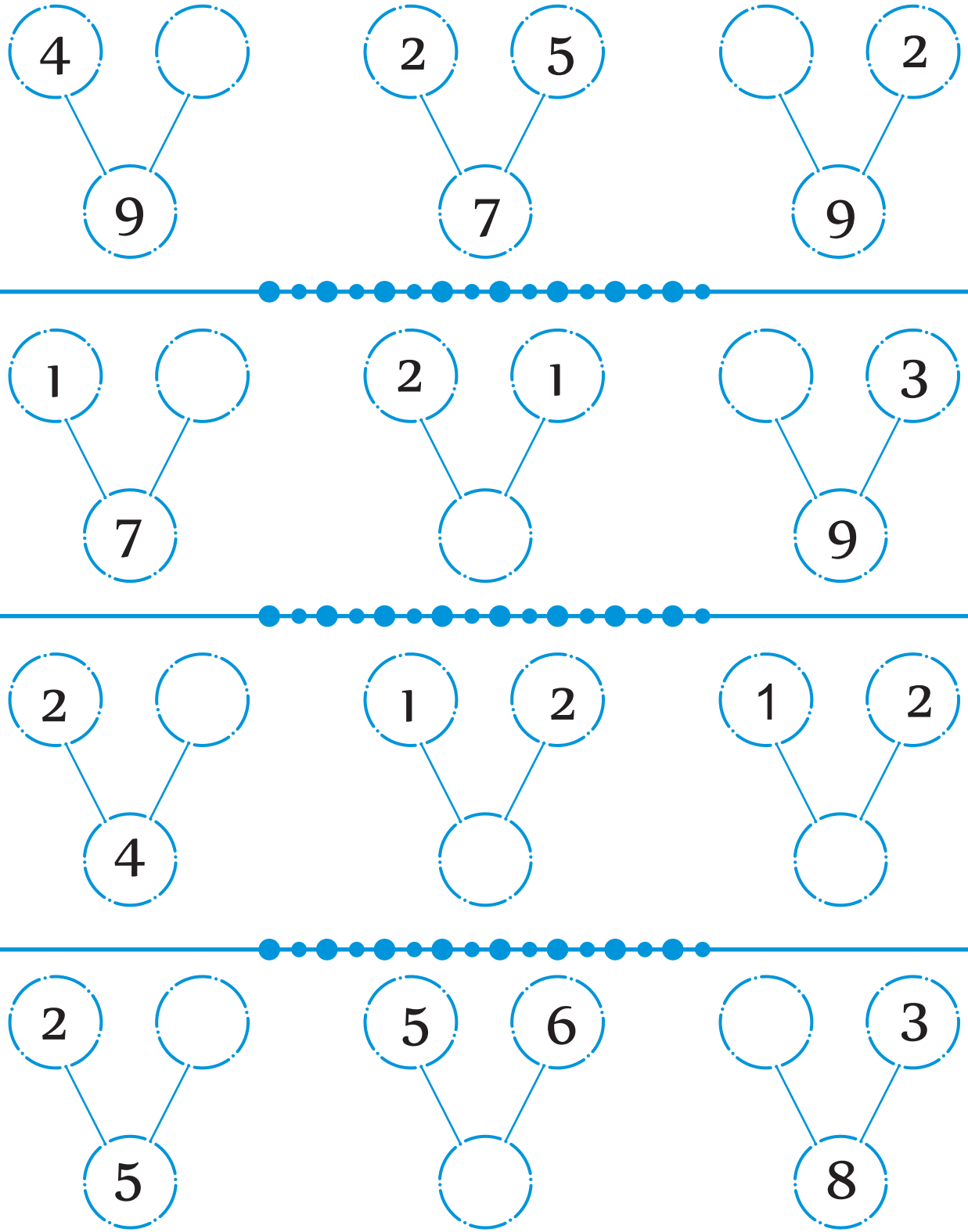

Skriv det tal der mangler, så tallet nederst bliver rigtigt.

©legoglektie.dk