Mit hæfte om kvadratrod

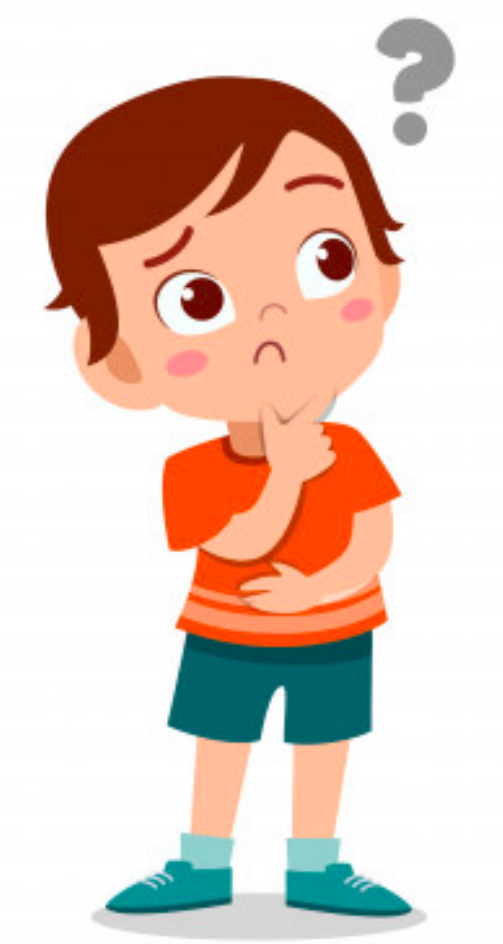

Mit navn:

© legoglektie.dk

Kvadratrod

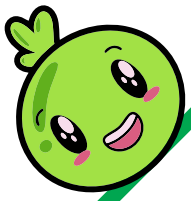

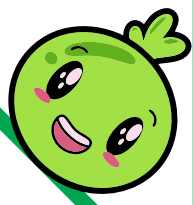

Find kvadratroden af de forskellige tal.

$\sqrt{121} =$

$\sqrt{64} =$

$\sqrt{81} =$

$\sqrt{4} =$

$\sqrt{100} =$

$\sqrt{9} =$

$\sqrt{144} =$

$\sqrt{36} =$

©legoglektie.dk

Potens

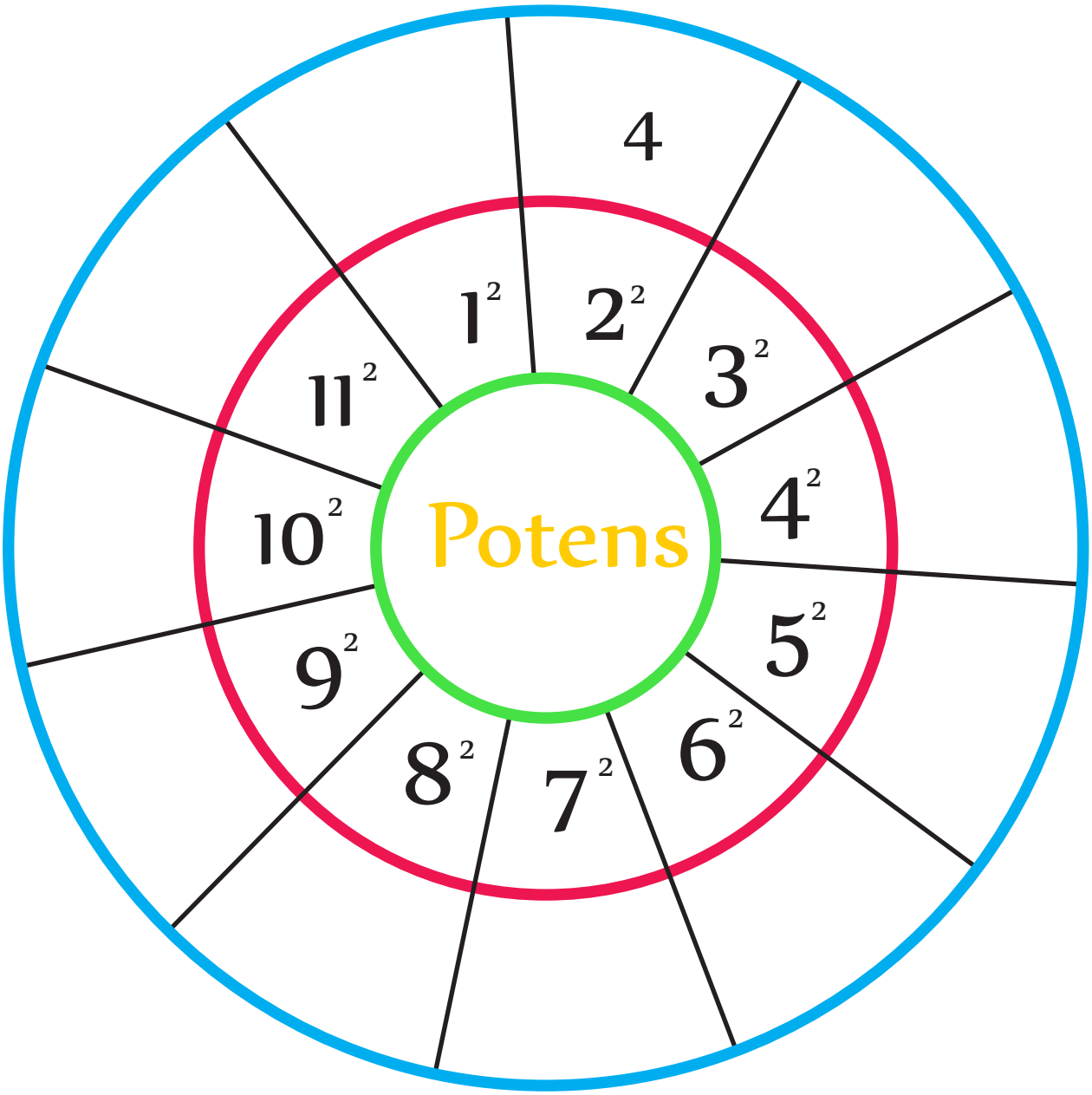

Find resultatet af hvert tal i den røde cirkel for at gøre hjulet færdigt.

©legoglektie.dk

Kvadratrod

$\sqrt{121} - \sqrt{16} =$ ☐

$\sqrt{144} - \sqrt{36} =$ ☐

$\sqrt{64} - \sqrt{9} =$ ☐

$\sqrt{25} + \sqrt{16} =$ ☐

$\sqrt{9} + \sqrt{81} =$ ☐

$\sqrt{81} - \sqrt{9} =$ ☐

©legoglektie.dk

Kvadratrod

Find kvadratroden af de forskellige tal.

$\sqrt{25}$

$\sqrt{225}$

$\sqrt{625}$

$\sqrt{1225}$

$\sqrt{2025}$

©legoglektie.dk